Second Term Questions - Level 1 (Social + Science)

Stamp

Name: .....

Section: ..... Date: .....

PM: 40
FM: 100

Q.1

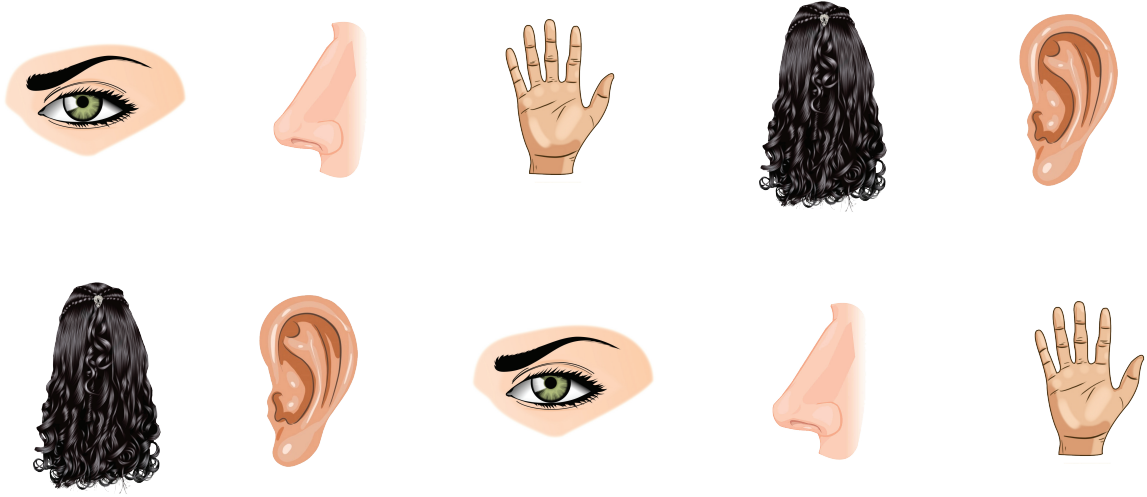

Match the following. 5x2 = 10

Q.2

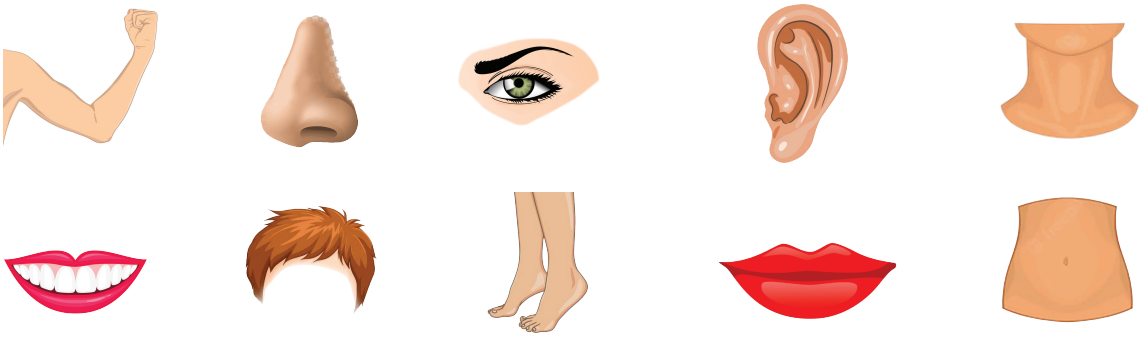

Circle the eye, nose, ear, hair, mouth, teeth. 6x2 = 12

Q.3

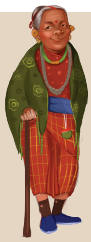

Colour the correct answer box. 5x2 = 10

- grandmother ☐
- grandfather ☐
- uncle ☐

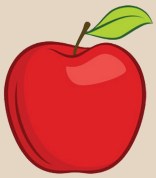

- apple ☐
- banana ☐
- potato ☐

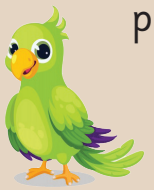

- parrot ☐
- dog ☐
- crow ☐

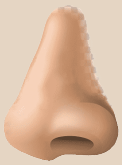

- eyes ☐
- nose ☐
- fingers ☐

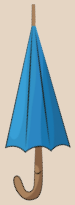

- umbrella ☐
- raincoat ☐
- globes ☐

Q.4

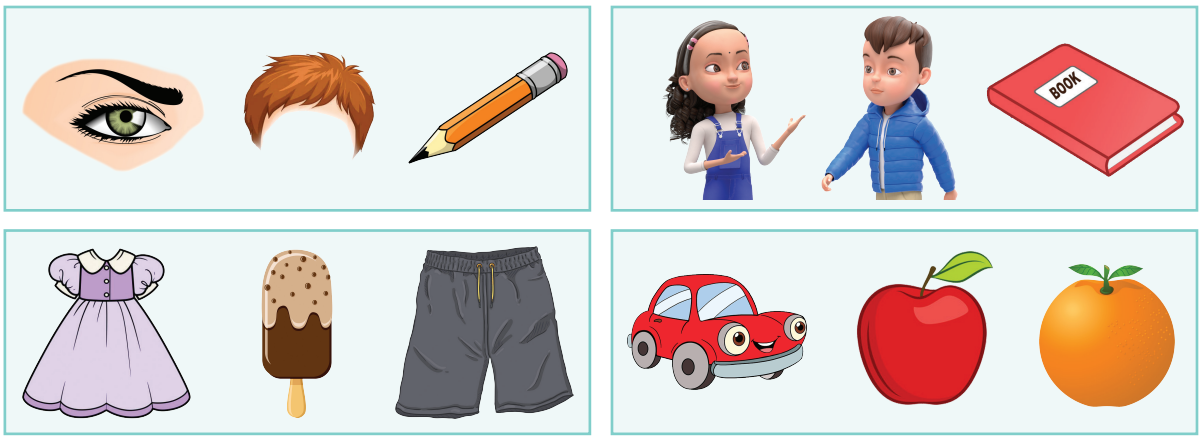

Cross odd one out. 4x2 = 8

Q.5

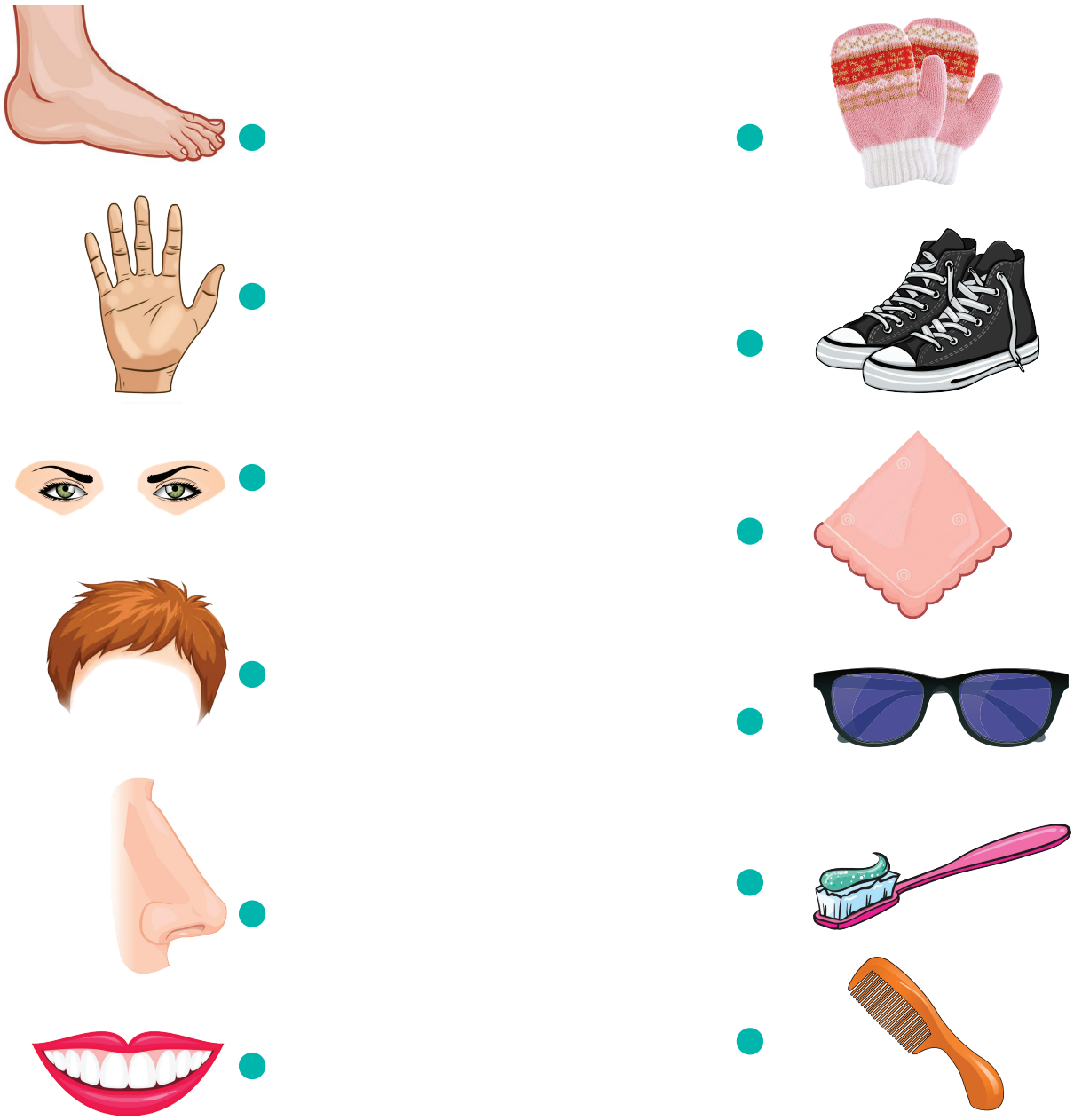

Match the following. 6x2 = 12

Q.6

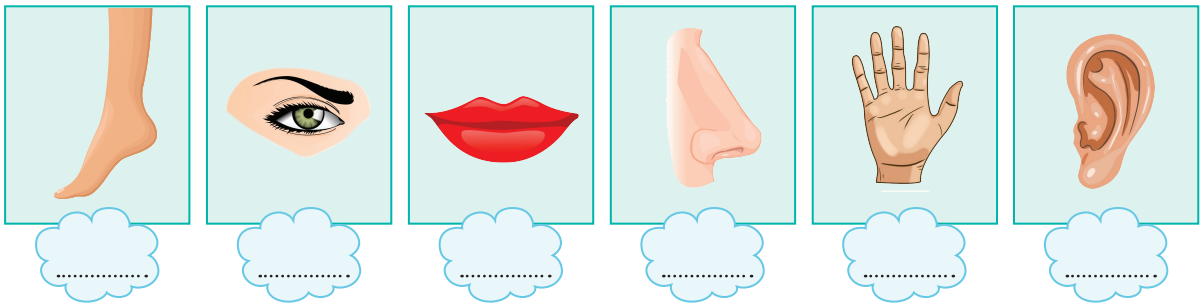

Write the beginning letters of the following. 6x2 = 12

....

Q.7

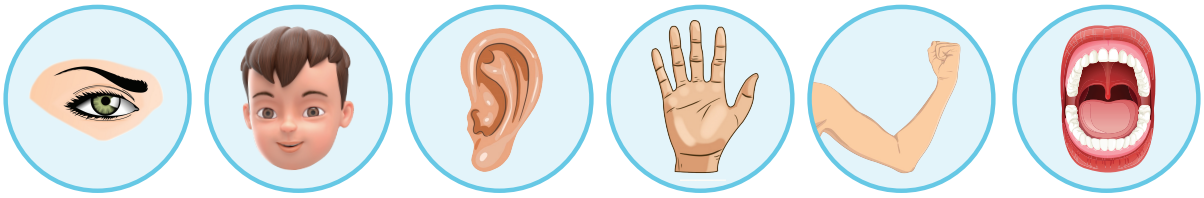

How many do you have? Count and write. 6x2 = 12

....

Q.8 Colour the correct beginning letters. 5x2 = 10

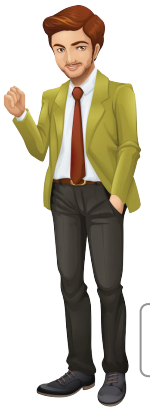

B F H

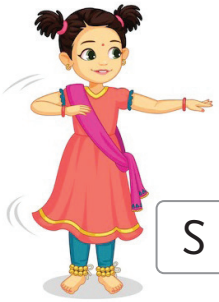

S T P

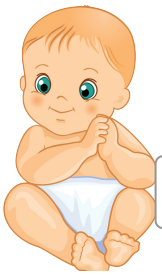

B S W

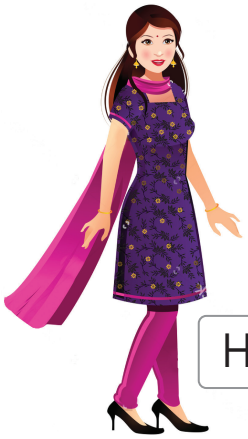

H V M

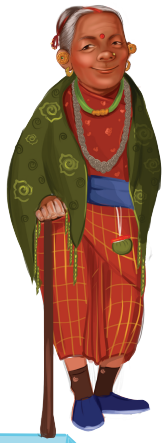

M G O

Q.9

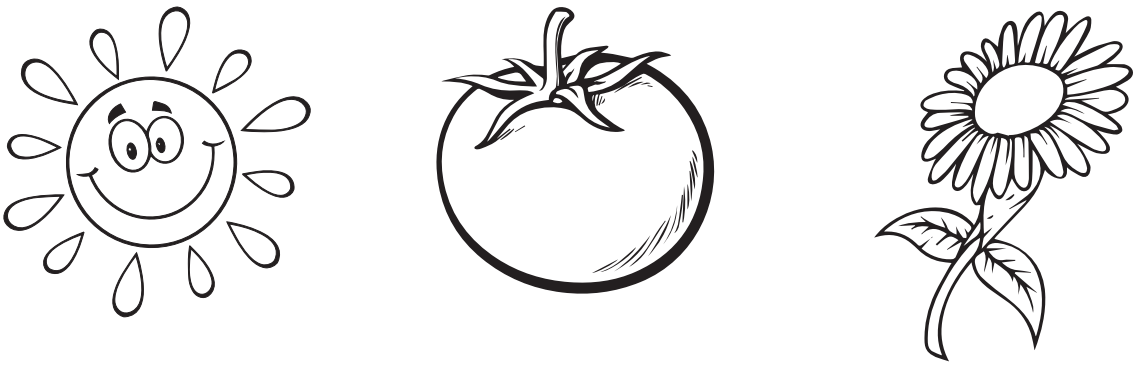

Colour the objects that are yellow. 2x2.5 = 5

Q.10

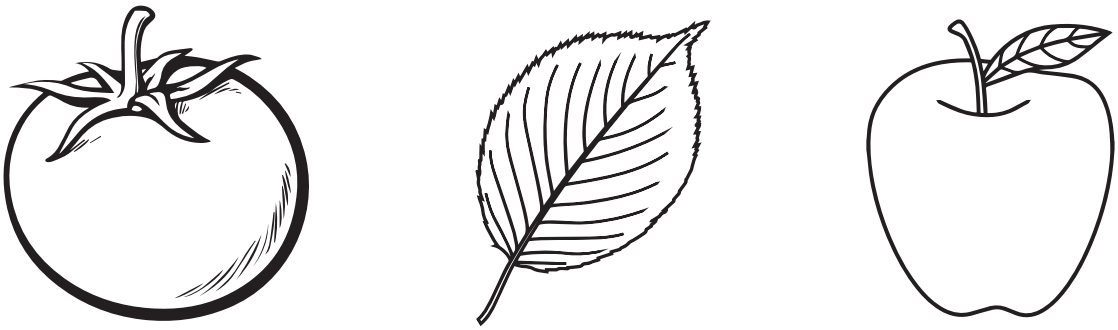

Colour the objects that are red. 2x2.5 = 5

Q.11

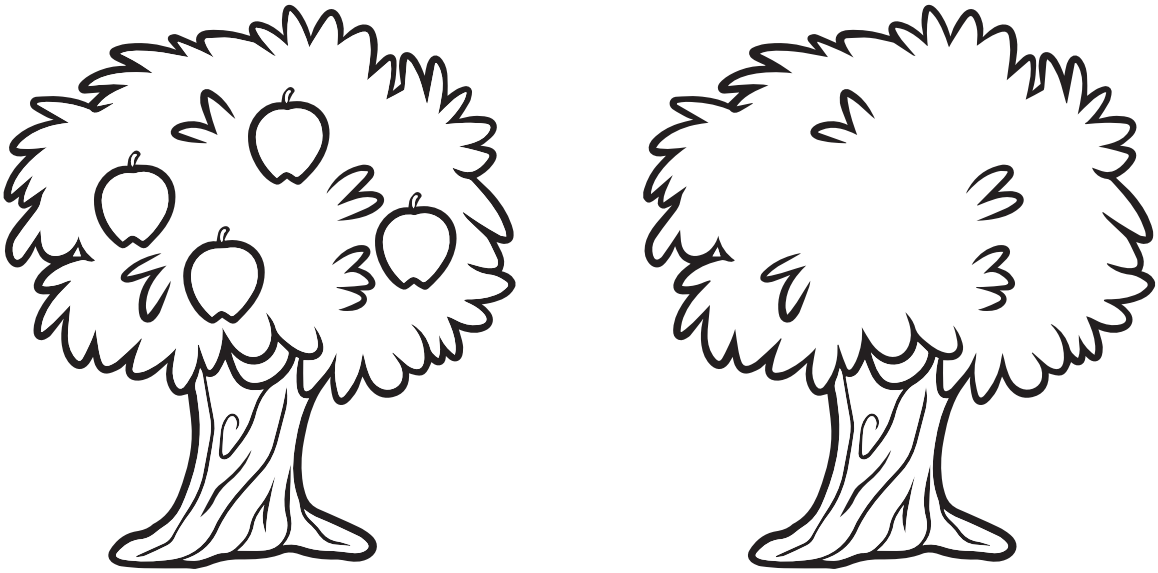

Colour the tree with zero apples. 2x1 = 2

Q.12

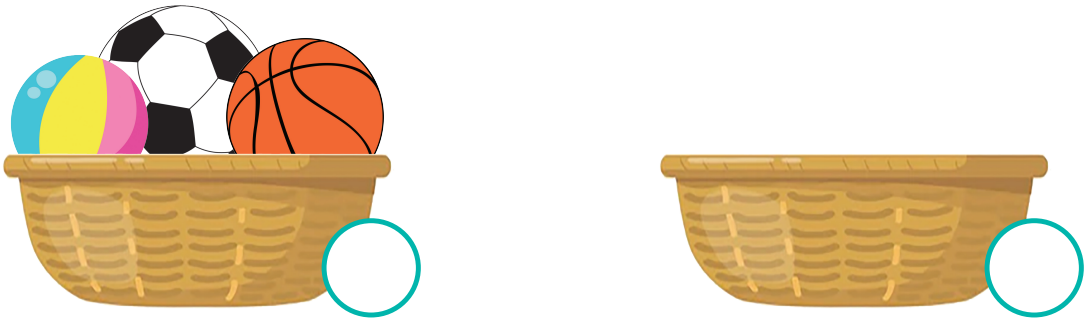

Tick the basket with zero ball. 2x1 = 2